Creating Clocks Name:

Draw the hour and minute hand on the clock so it represents the time shown.

1)

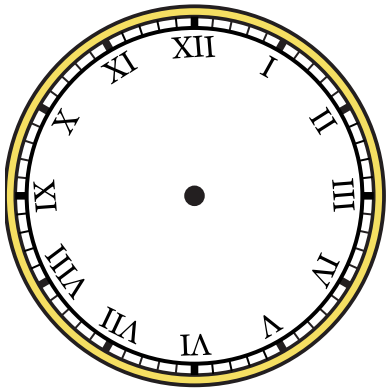

11:50

2)

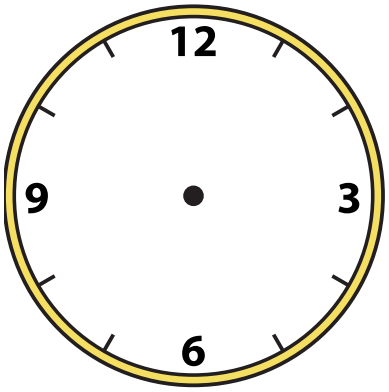

12:15

3) 8:25

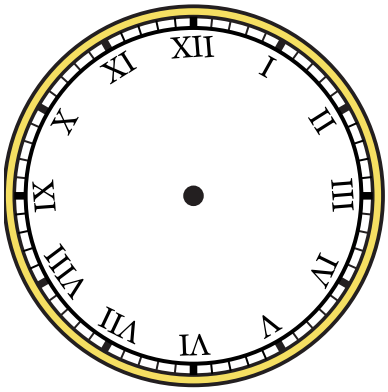

4) 7:35

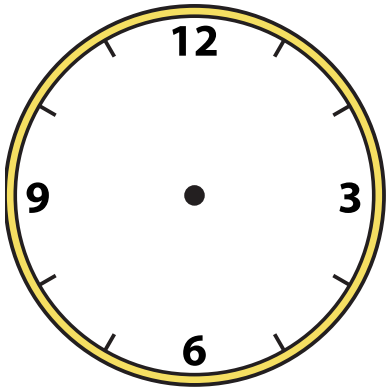

5) 7:10

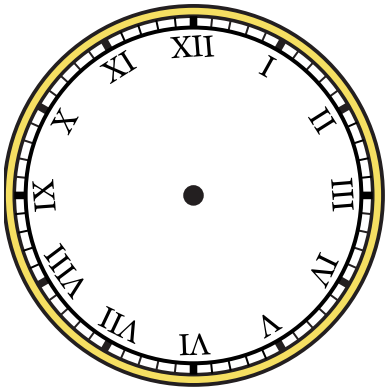

6) 6:25

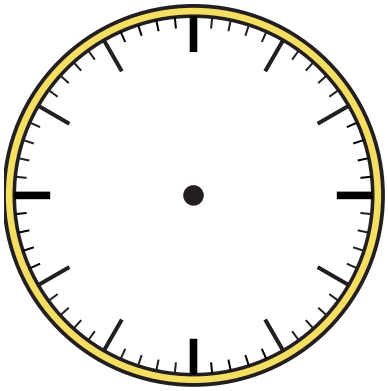

7) 6:05

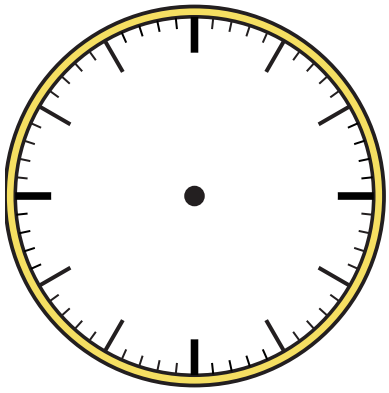

8) 6:30

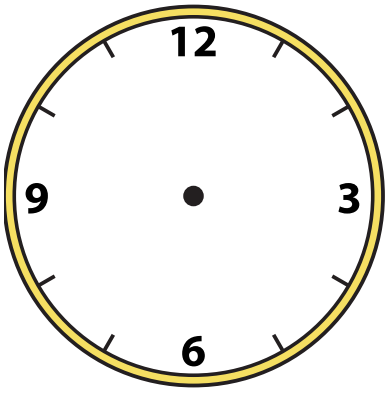

9) 3:00

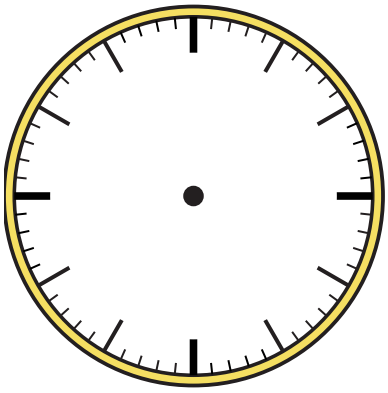

Creating Clocks

Name: **Answer Key**

Draw the hour and minute hand on the clock so it represents the time shown.

1)

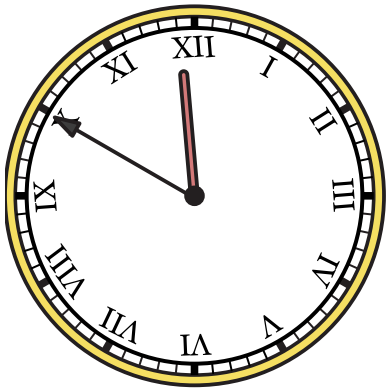

11:50

2)

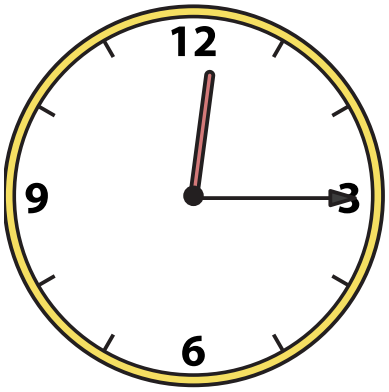

12:15

3) 8:25

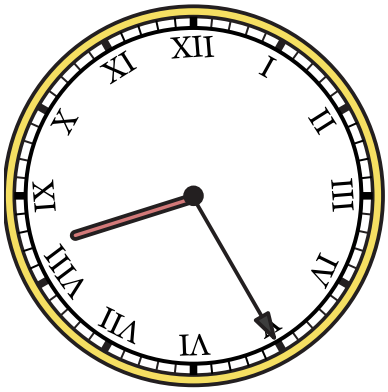

4) 7:35

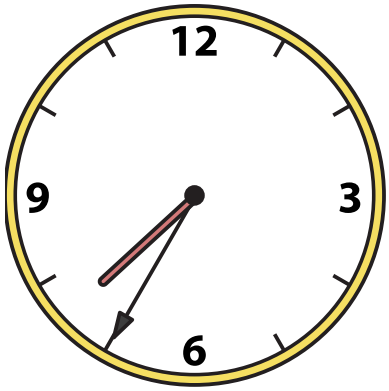

5) 7:10

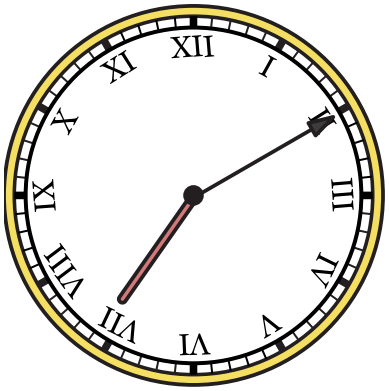

6) 6:25

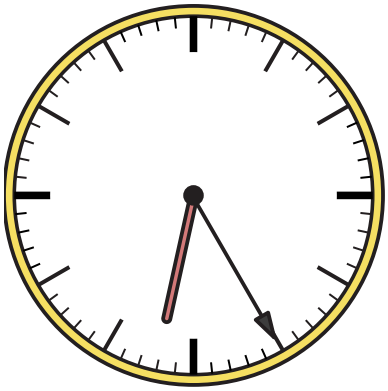

7) 6:05

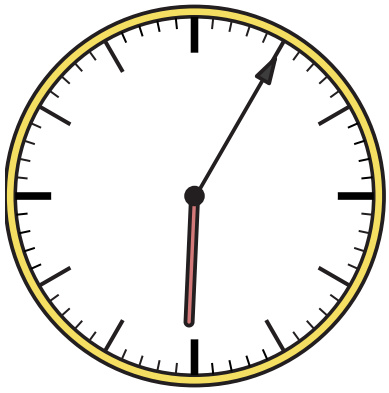

8) 6:30

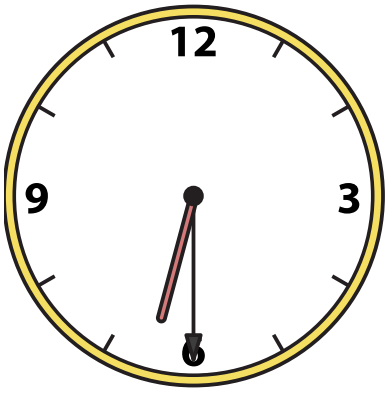

9) 3:00

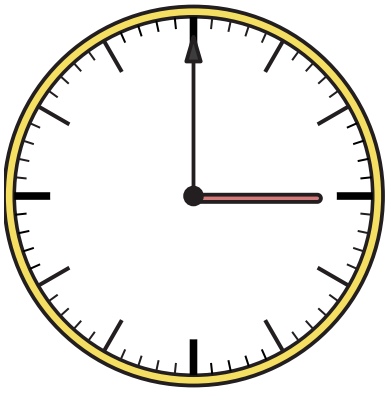

1-9	89	78	67	56	44	33	22	11	0