Finding Decimals on a Numberline

Name:

Use the number lines to answer the questions.

1)

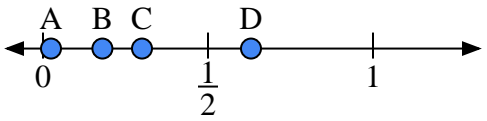

a) Which letter best represents the location of 0.3?

b) Which letter best represents the location of 0.18?

2)

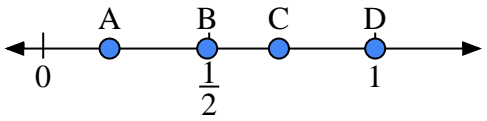

a) Which letter best represents the location of 0.2?

b) Which letter best represents the location of 0.71?

3)

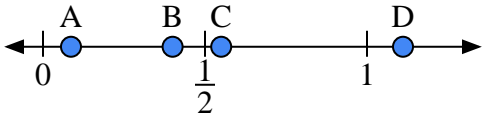

a) Which letter best represents the location of 0.4?

b) Which letter best represents the location of 0.55?

4)

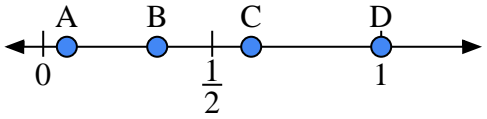

a) Which letter best represents the location of 1.0?

b) Which letter best represents the location of 0.07?

5)

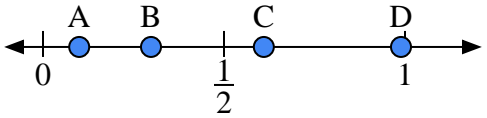

a) Which letter best represents the location of 0.10?

b) Which letter best represents the location of 0.61?

6)

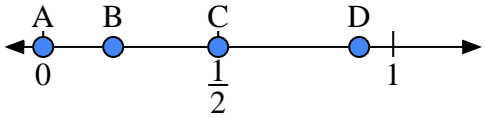

a) Which letter best represents the location of 0.00?

b) Which letter best represents the location of 0.50?

7)

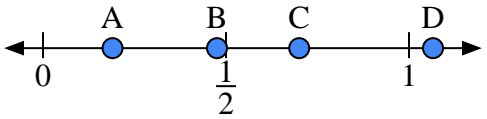

a) Which letter best represents the location of 0.70?

b) Which letter best represents the location of 0.19?

8)

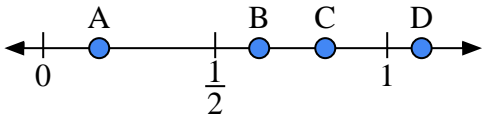

a) Which letter best represents the location of 1.1?

b) Which letter best represents the location of 0.82?

Answers

1a. _____

1b. _____

2a. _____

2b. _____

3a. _____

3b. _____

4a. _____

4b. _____

5a. _____

5b. _____

6a. _____

6b. _____

7a. _____

7b. _____

8a. _____

8b. _____

1-8	88	75	63	50	38	25	13	0

Finding Decimals on a Numberline

Name: **Answer Key**

Use the number lines to answer the questions.

1)

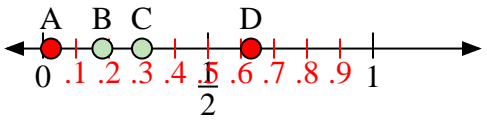

a) Which letter best represents the location of 0.3?

b) Which letter best represents the location of 0.18?

2)

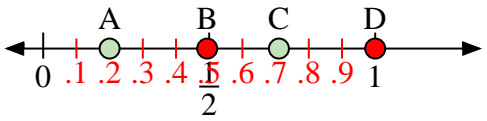

a) Which letter best represents the location of 0.2?

b) Which letter best represents the location of 0.71?

3)

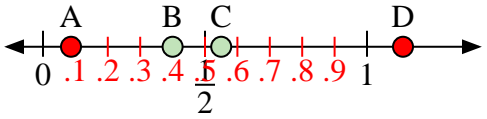

a) Which letter best represents the location of 0.4?

b) Which letter best represents the location of 0.55?

4)

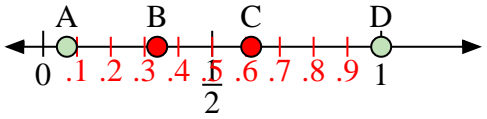

a) Which letter best represents the location of 1.0?

b) Which letter best represents the location of 0.07?

5)

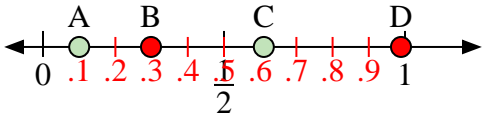

a) Which letter best represents the location of 0.10?

b) Which letter best represents the location of 0.61?

6)

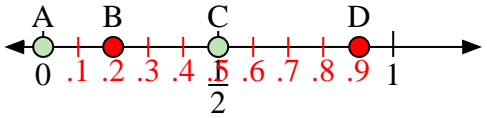

a) Which letter best represents the location of 0.00?

b) Which letter best represents the location of 0.50?

7)

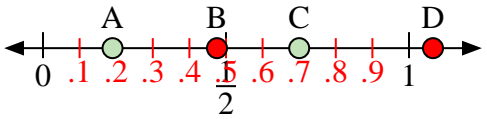

a) Which letter best represents the location of 0.70?

b) Which letter best represents the location of 0.19?

8)

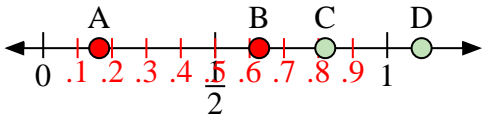

a) Which letter best represents the location of 1.1?

b) Which letter best represents the location of 0.82?

Answers

1a. C
1b. B
2a. A
2b. C
3a. B
3b. C
4a. D
4b. A
5a. A
5b. C
6a. A
6b. C
7a. C
7b. A
8a. D
8b. C

1-8	88	75	63	50	38	25	13	0