Creating Clocks Name:

Draw the hour and minute hand on the clock so it represents the time shown.

1) 1:37

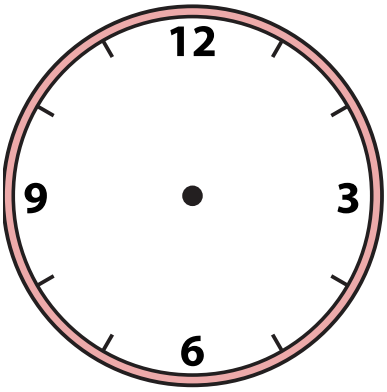

2) 8:21

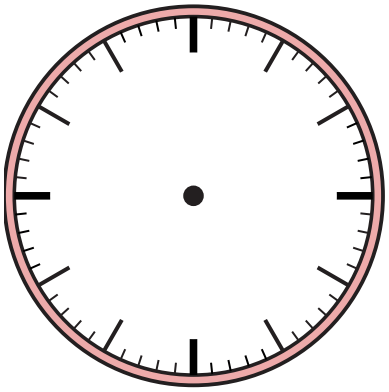

3) 1:12

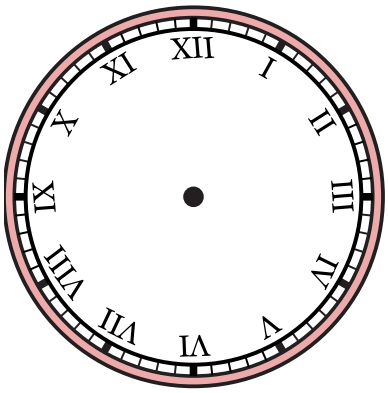

4)

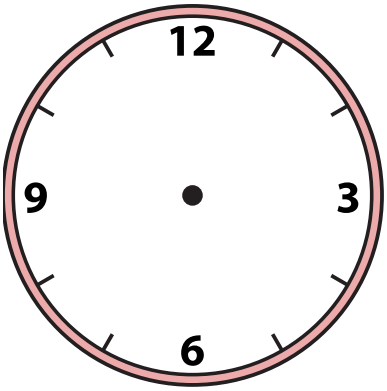

12:42

5) 4:16

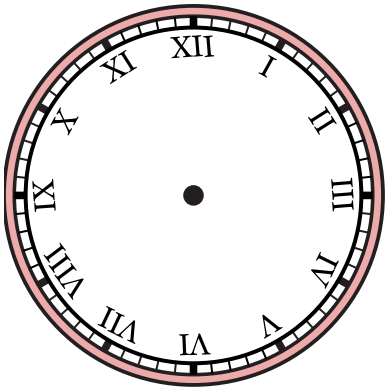

6)

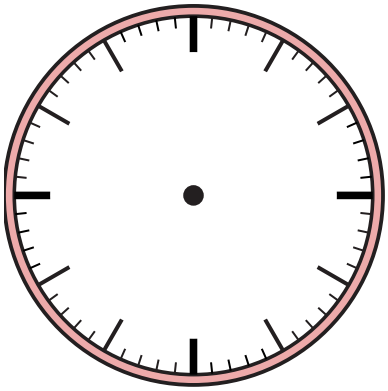

10:18

7) 6:57

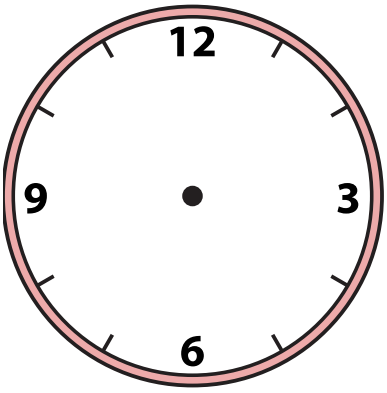

8) 2:58

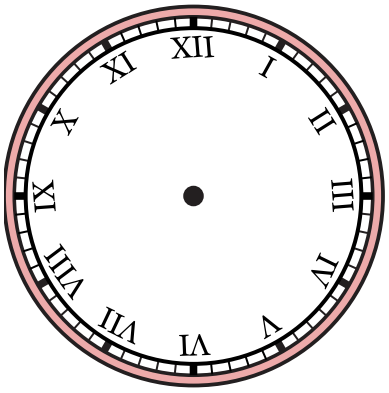

9) 4:29

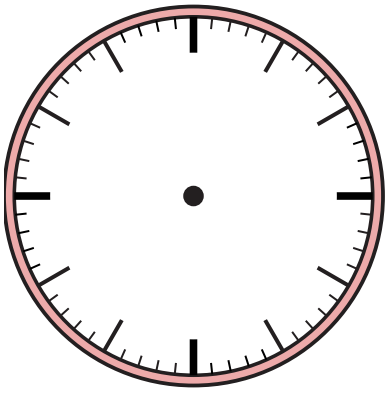

1-9	89	78	67	56	44	33	22	11	0

Name: **Answer Key**

Draw the hour and minute hand on the clock so it represents the time shown.

1) 1:37

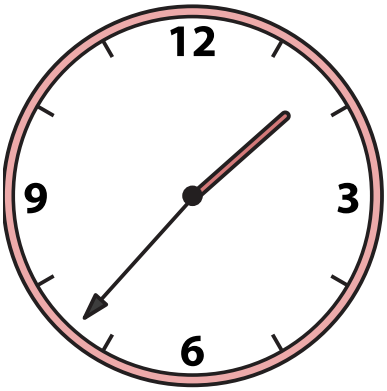

2) 8:21

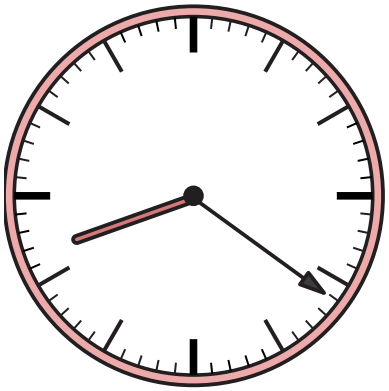

3) 1:12

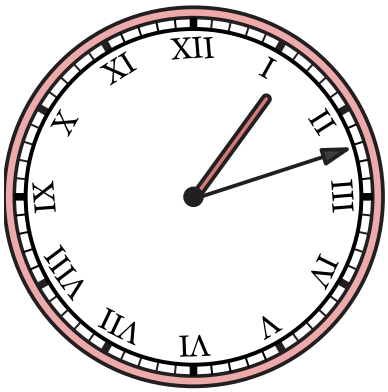

4)

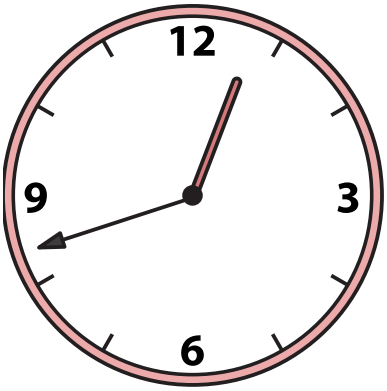

12:42

5) 4:16

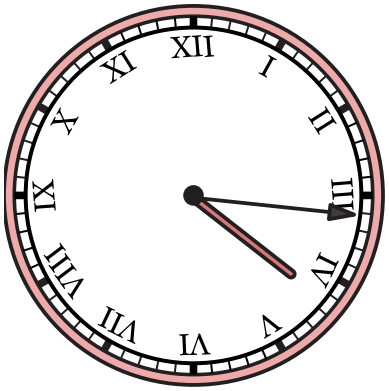

6)

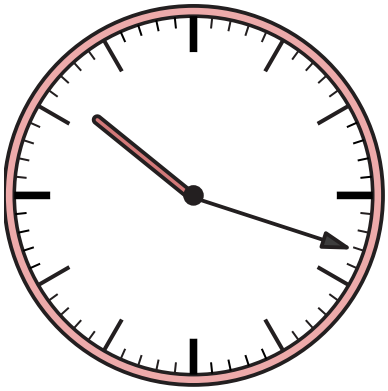

10:18

7) 6:57

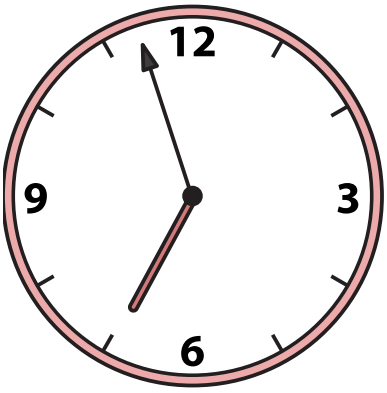

8) 2:58

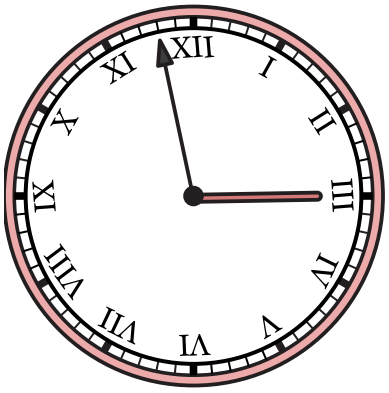

9) 4:29

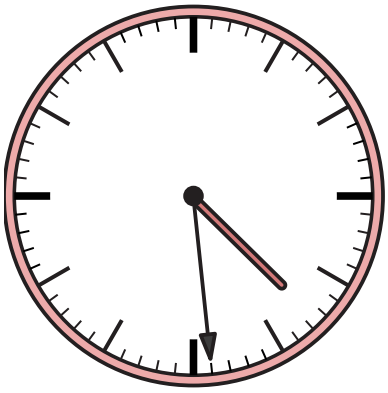

1-9	89	78	67	56	44	33	22	11	0