Draw the hour and minute hand on the clock so it represents the time shown.

1)

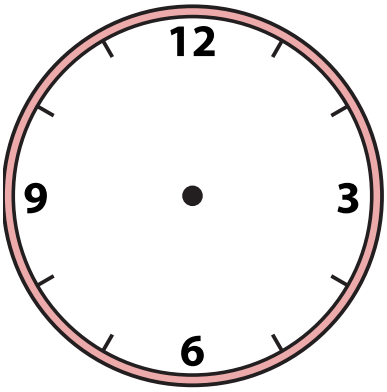

12:22

2) 6:44

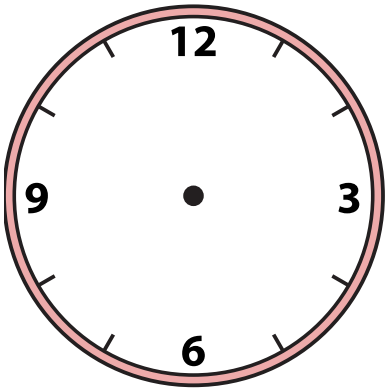

3) 7:18

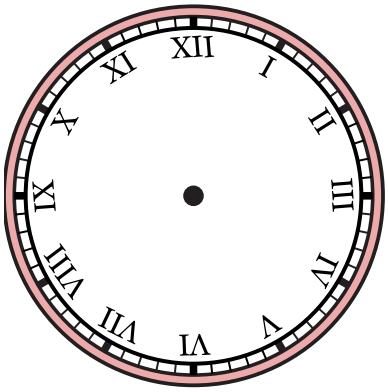

4) 8:51

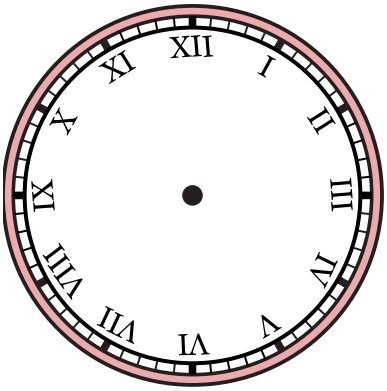

5) 2:09

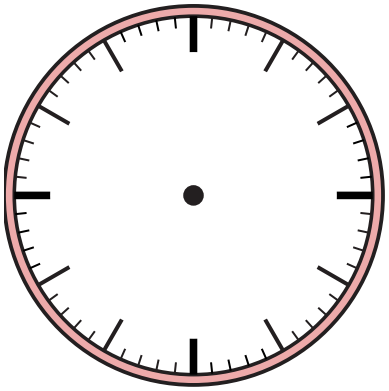

6) 2:03

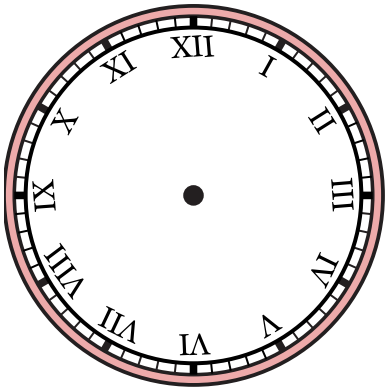

7)

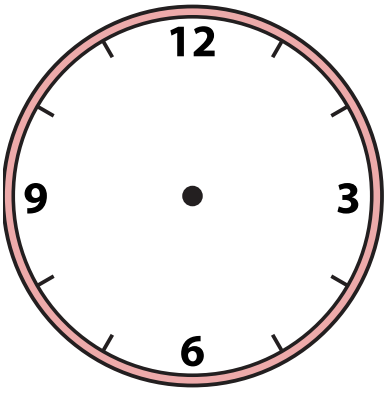

12:29

8) 2:35

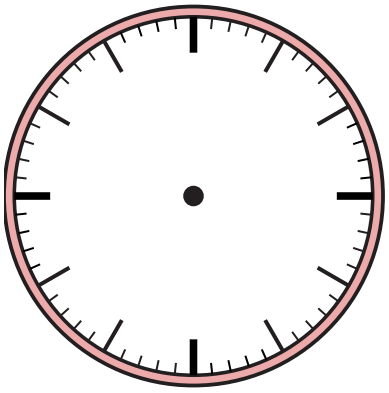

9) 9:31

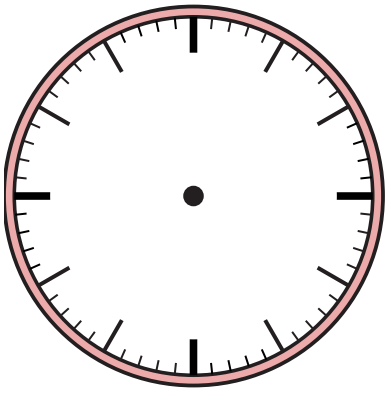

1-9	89	78	67	56	44	33	22	11	0

Draw the hour and minute hand on the clock so it represents the time shown.

1)

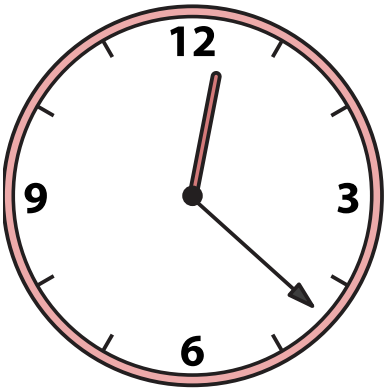

12:22

2) 6:44

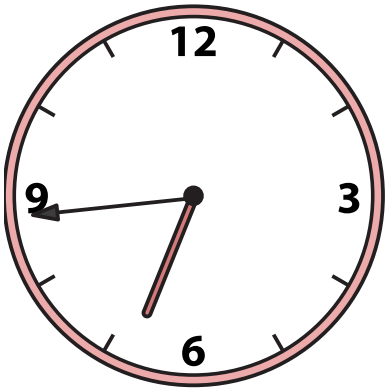

3) 7:18

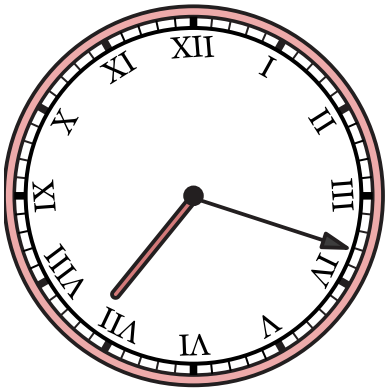

4) 8:51

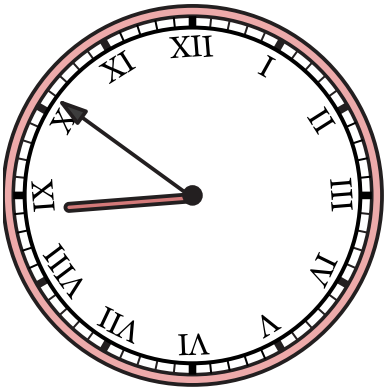

5) 2:09

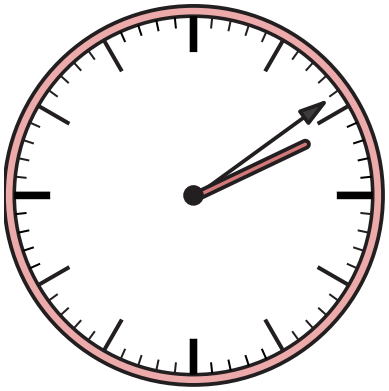

6) 2:03

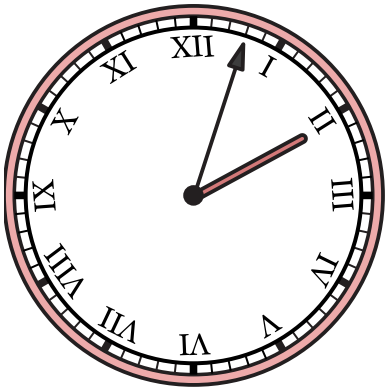

7)

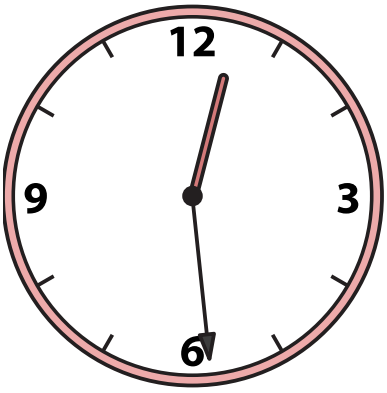

12:29

8) 2:35

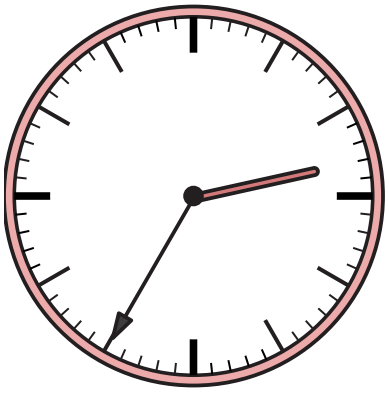

9) 9:31

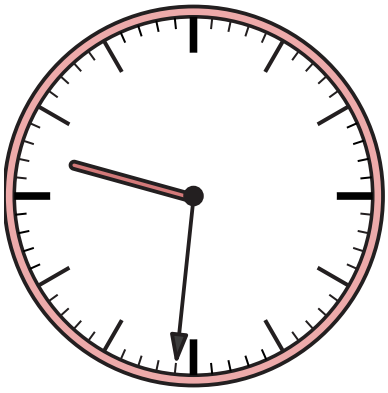

1-9	89	78	67	56	44	33	22	11	0