Creating Clocks Name:

Draw the hour and minute hand on the clock so it represents the time shown.

1)

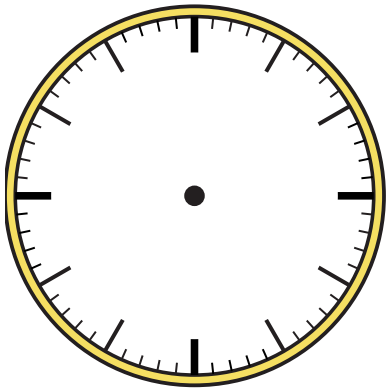

11:55

2) 7:15

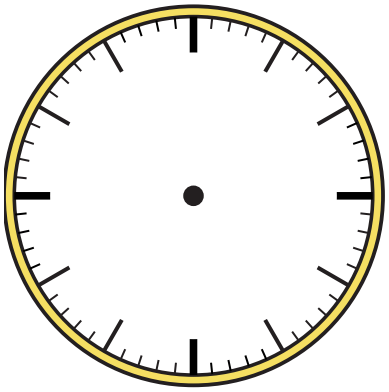

3) 8:15

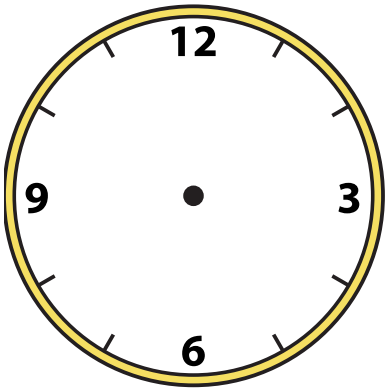

4)

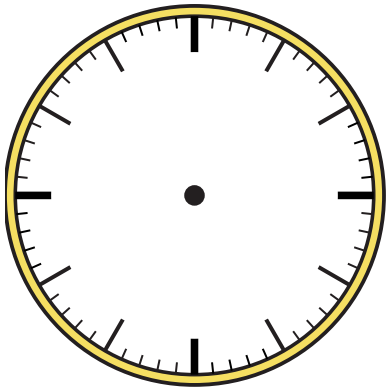

10:15

5) 8:25

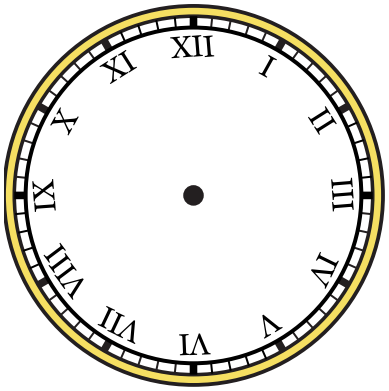

6) 2:05

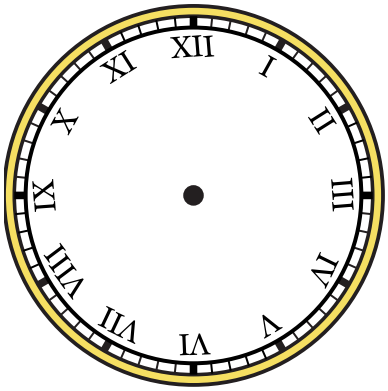

7)

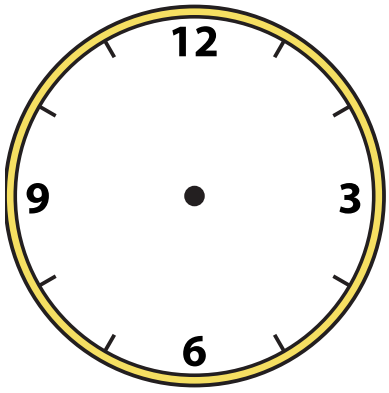

12:40

8)

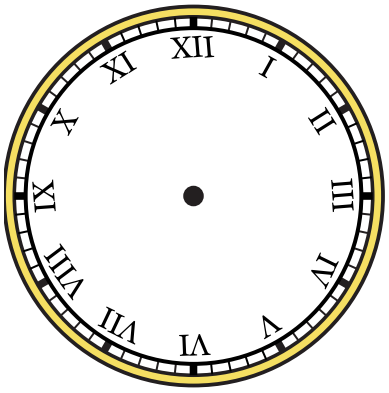

12:30

9)

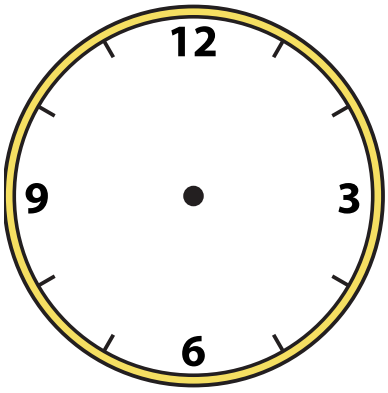

12:50

Creating Clocks Name: **Answer Key**

Draw the hour and minute hand on the clock so it represents the time shown.

1)

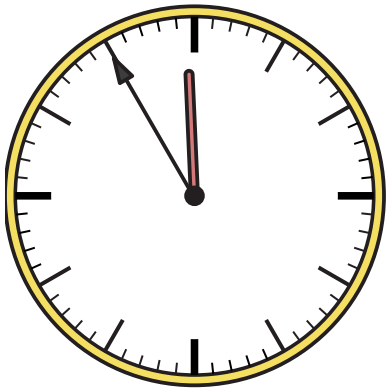

11:55

2) 7:15

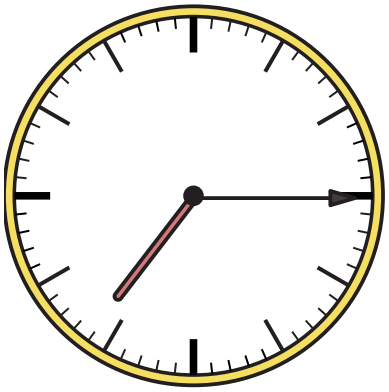

3) 8:15

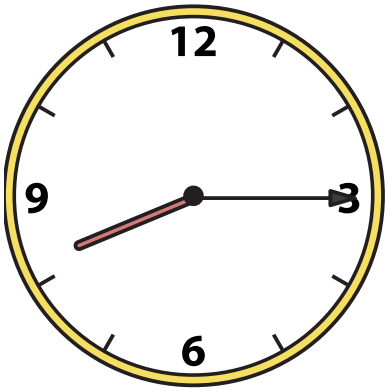

4)

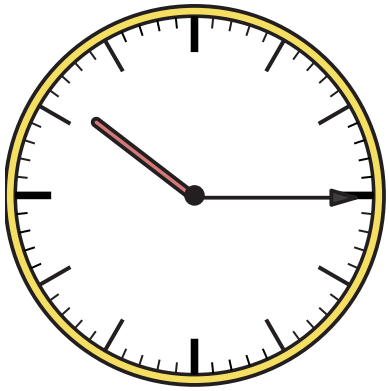

10:15

5) 8:25

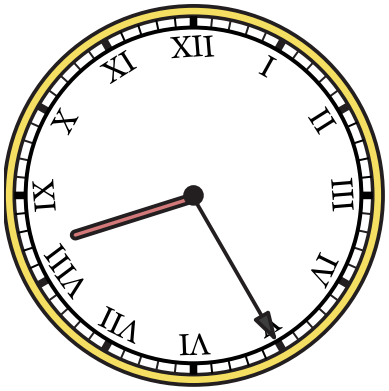

6) 2:05

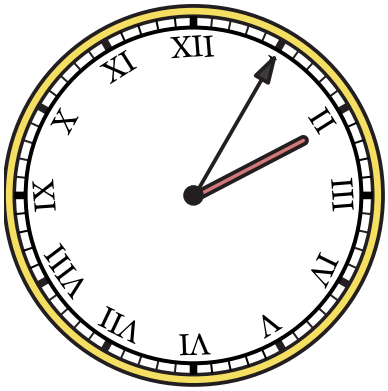

7)

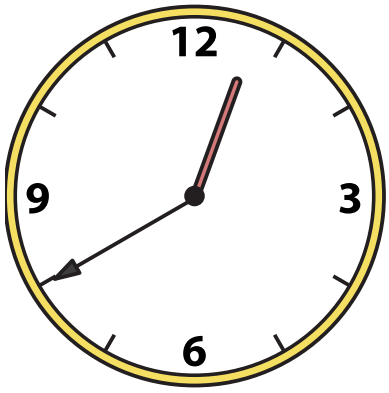

12:40

8)

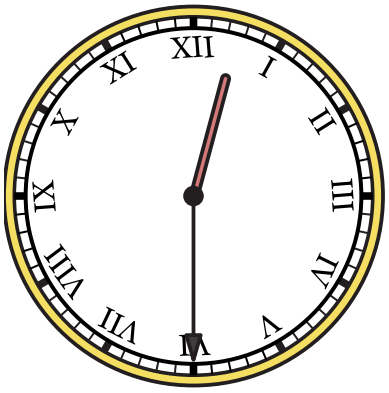

12:30

9)

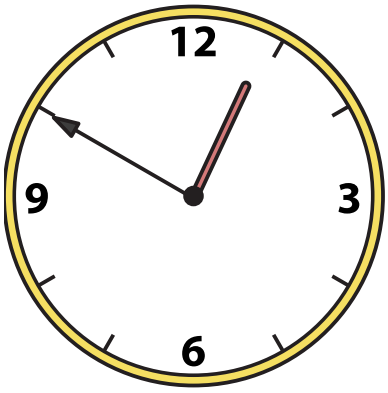

12:50

1-9	89	78	67	56	44	33	22	11	0