Creating Clocks Name:

Draw the hour and minute hand on the clock so it represents the time shown.

1) 1:35

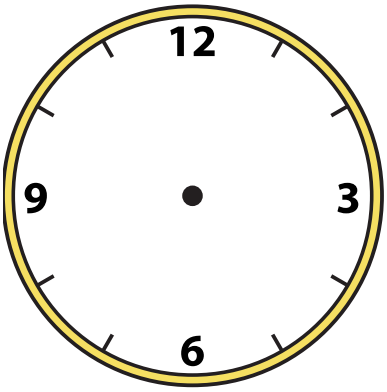

2) 8:20

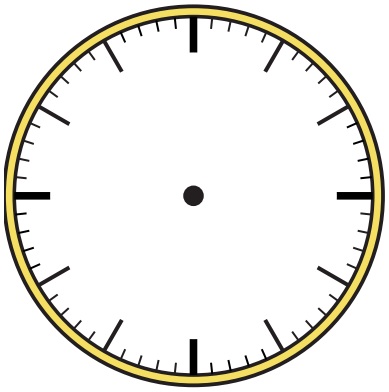

3) 1:10

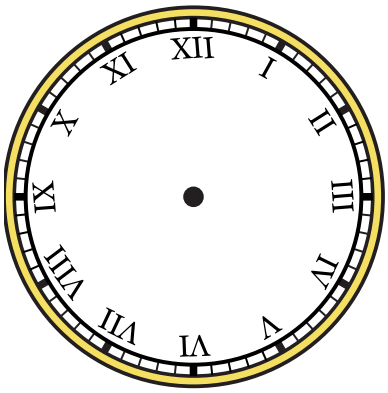

4)

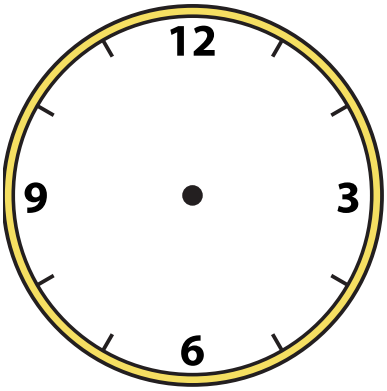

12:40

5) 4:15

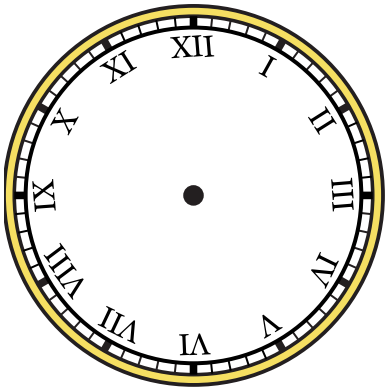

6)

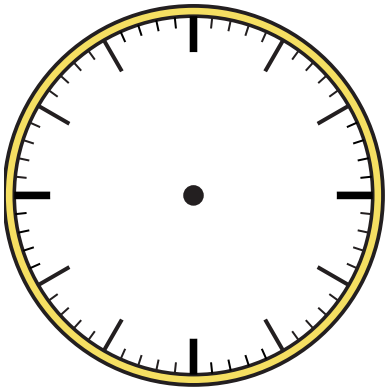

10:15

7) 6:55

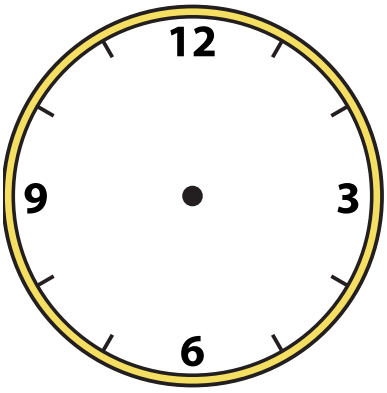

8) 2:55

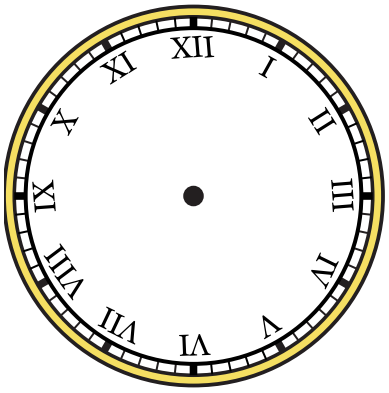

9) 4:25

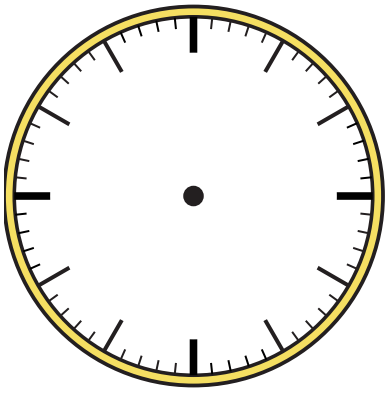

1-9	89	78	67	56	44	33	22	11	0

Creating Clocks Name: **Answer Key**

Draw the hour and minute hand on the clock so it represents the time shown.

1) 1:35

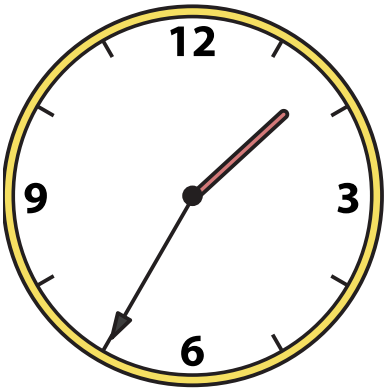

2) 8:20

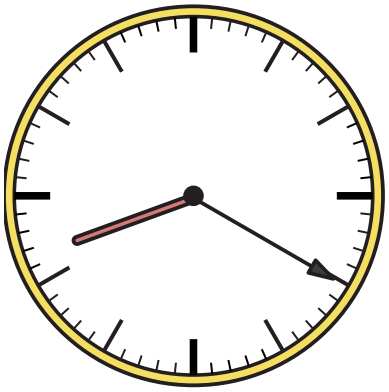

3) 1:10

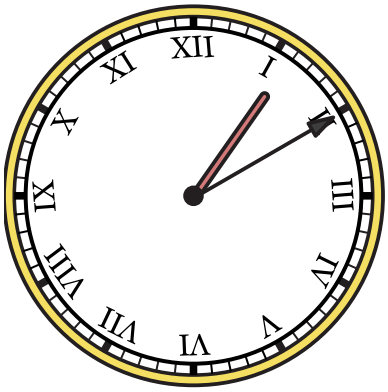

4)

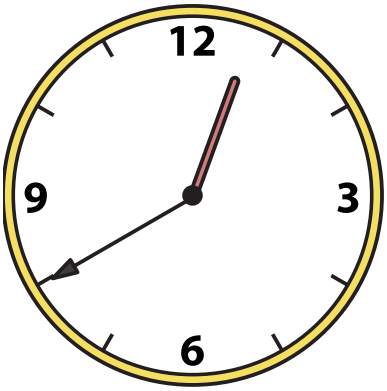

12:40

5) 4:15

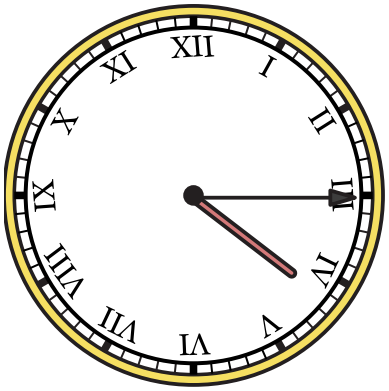

6)

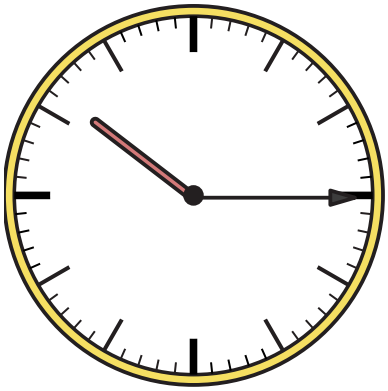

10:15

7) 6:55

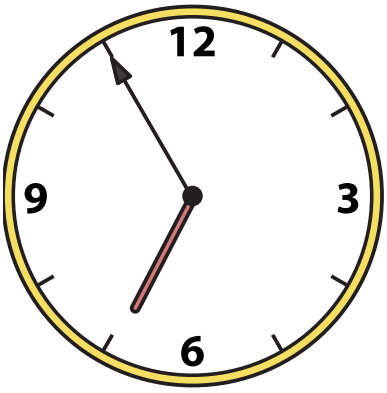

8) 2:55

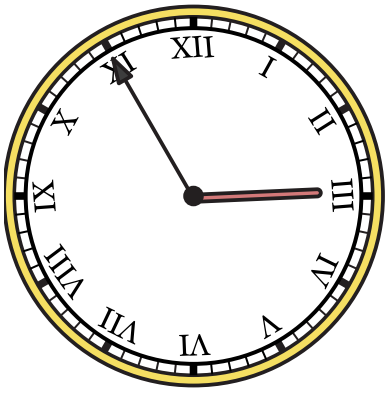

9) 4:25

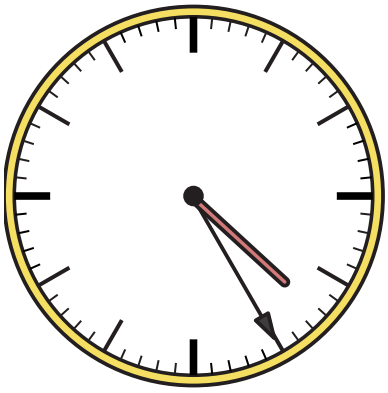

1-9	89	78	67	56	44	33	22	11	0