Creating Clocks Name:

Draw the hour and minute hand on the clock so it represents the time shown.

1) 6:05

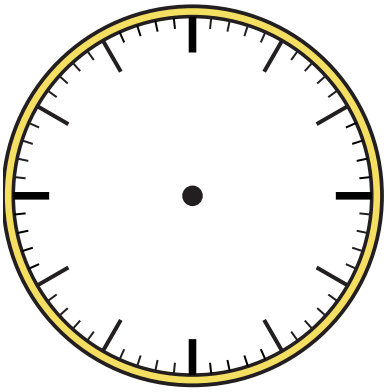

2)

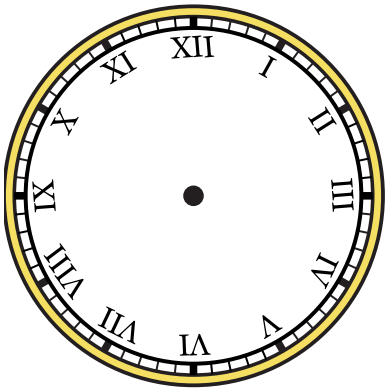

11:40

3)

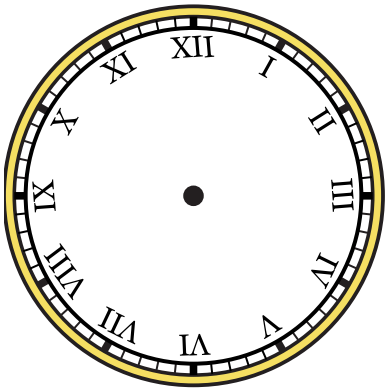

12:25

4) 9:15

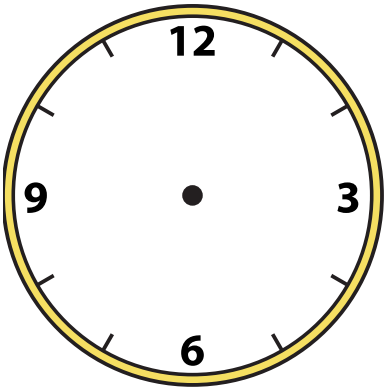

5)

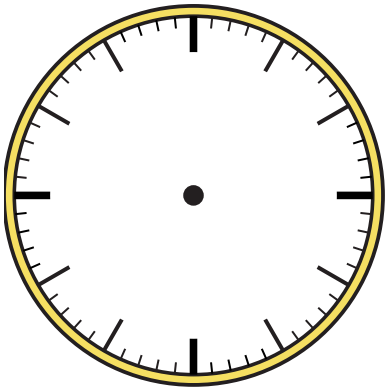

12:00

6) 3:55

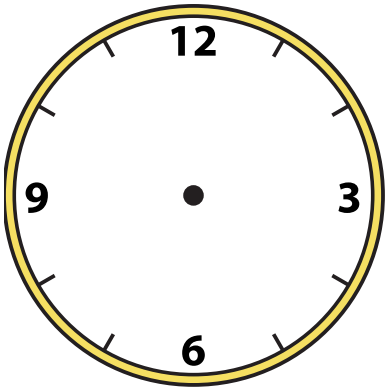

7)

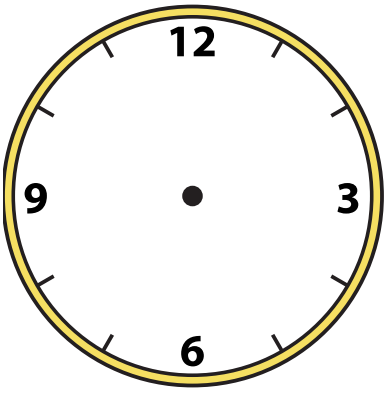

10:30

8) 3:05

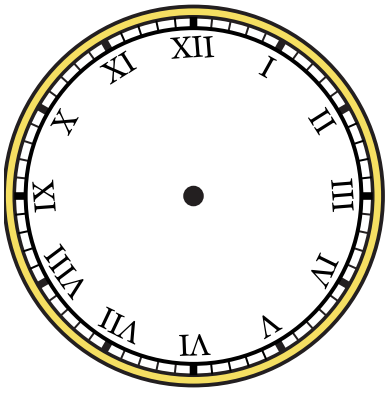

9)

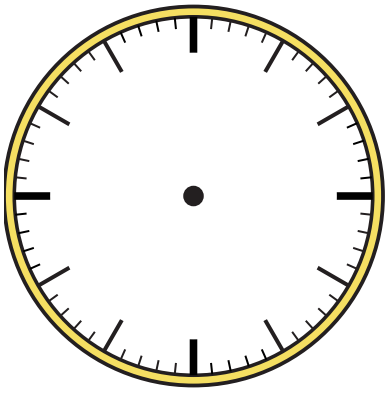

11:15

1-9	89	78	67	56	44	33	22	11	0

Draw the hour and minute hand on the clock so it represents the time shown.

1) 6:05

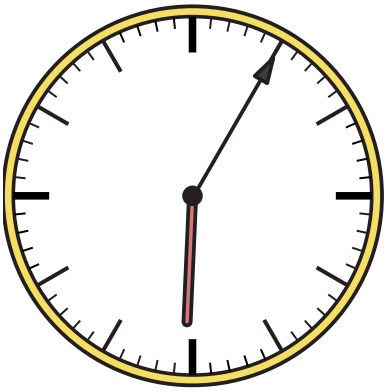

2)

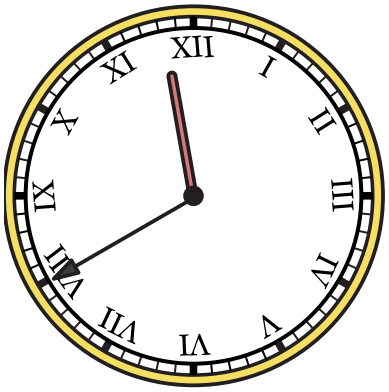

11:40

3)

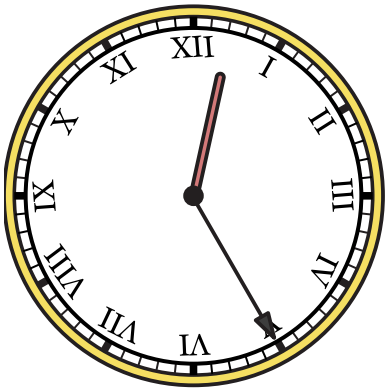

12:25

4) 9:15

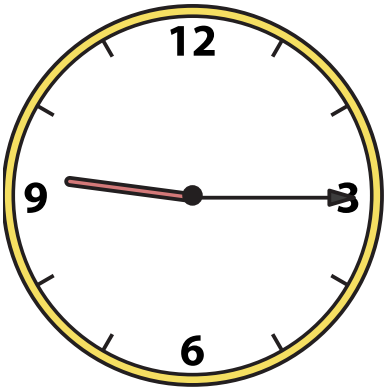

5)

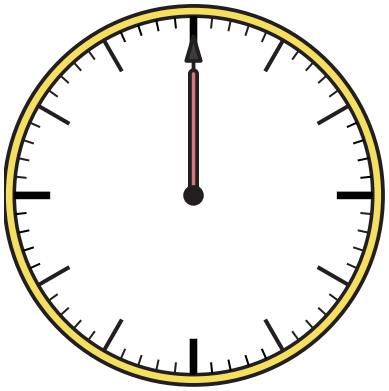

12:00

6) 3:55

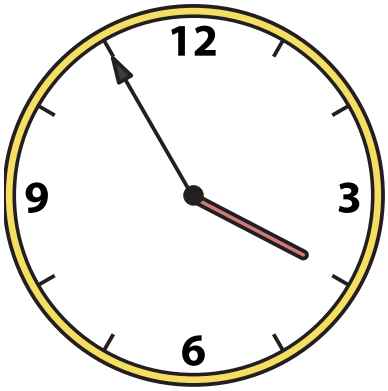

7)

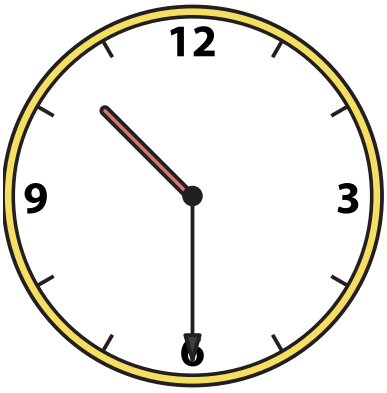

10:30

8) 3:05

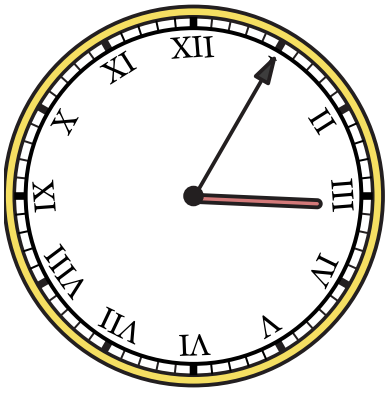

9)

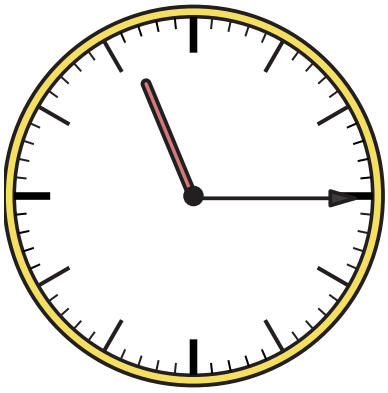

11:15

1-9	89	78	67	56	44	33	22	11	0