Creating Clocks Name:

Draw the hour and minute hand on the clock so it represents the time shown.

1)

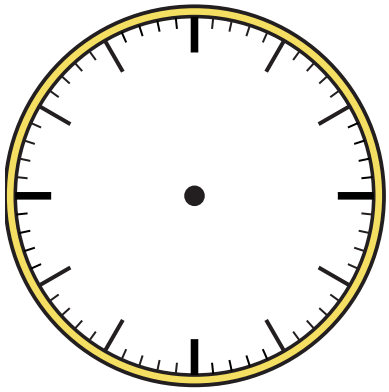

12:30

2) 7:45

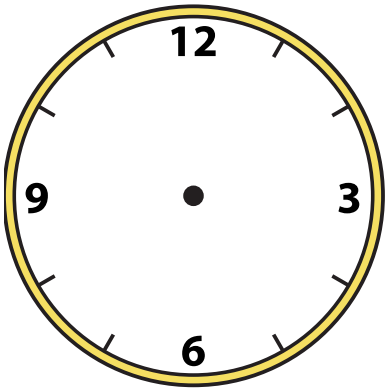

3) 4:25

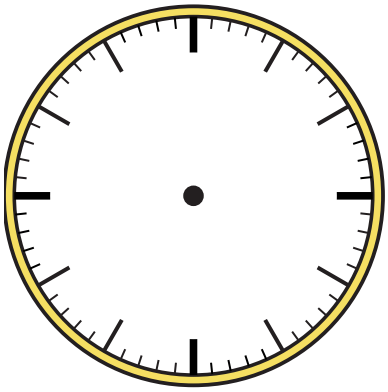

4)

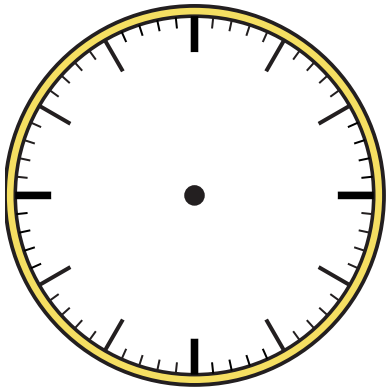

12:55

5) 2:40

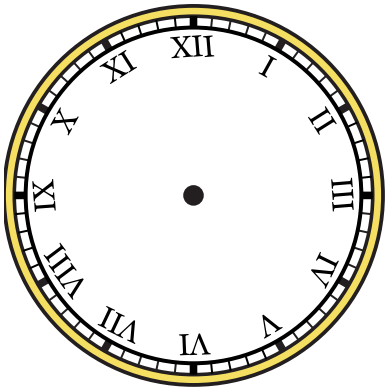

6) 1:40

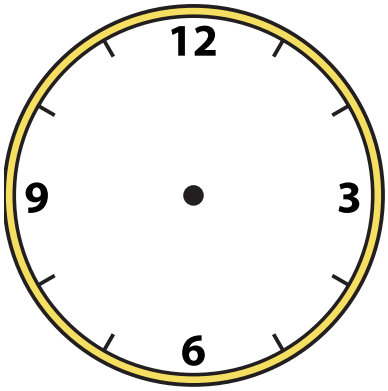

7) 6:20

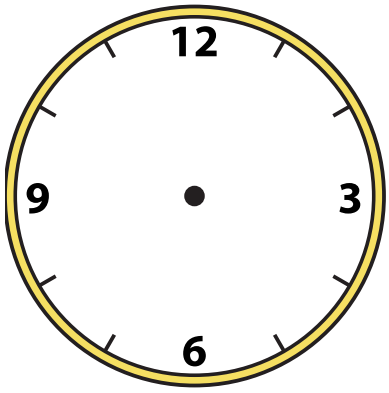

8) 7:30

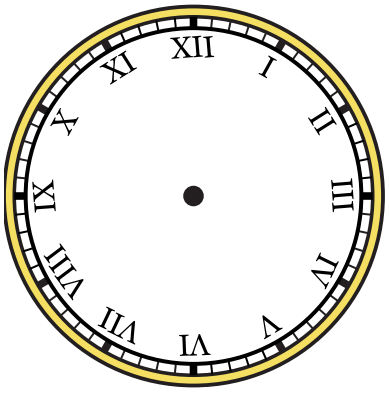

9) 3:10

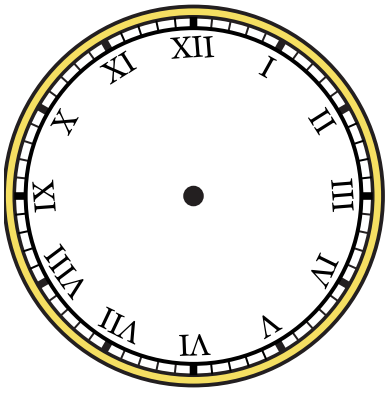

Creating Clocks

Name: **Answer Key**

Draw the hour and minute hand on the clock so it represents the time shown.

1)

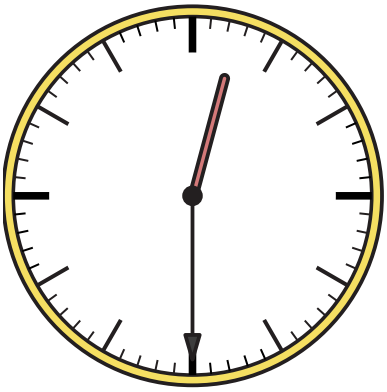

12:30

2) 7:45

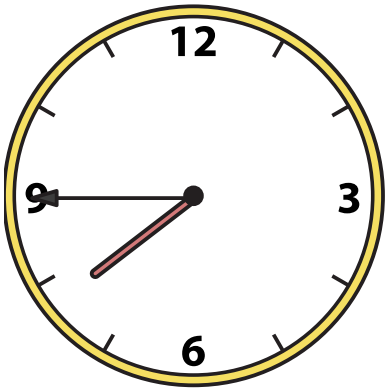

3) 4:25

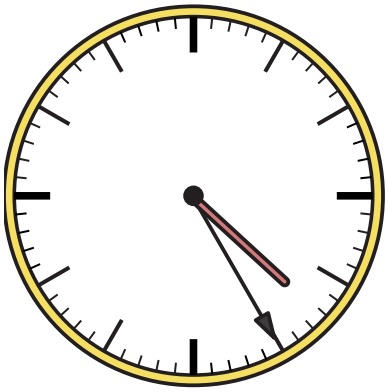

4)

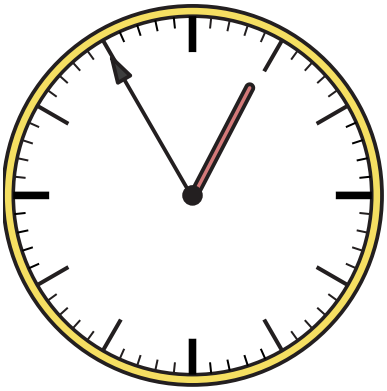

12:55

5) 2:40

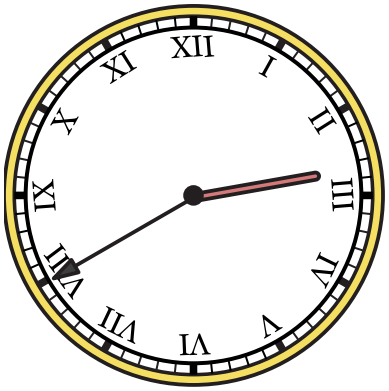

6) 1:40

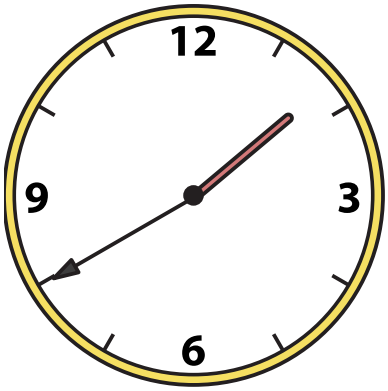

7) 6:20

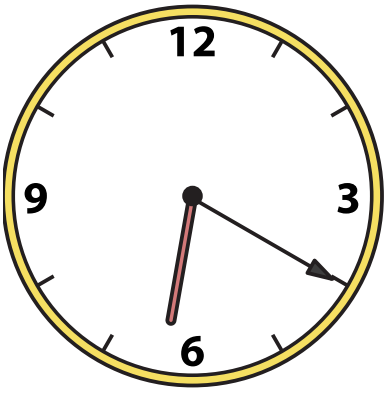

8) 7:30

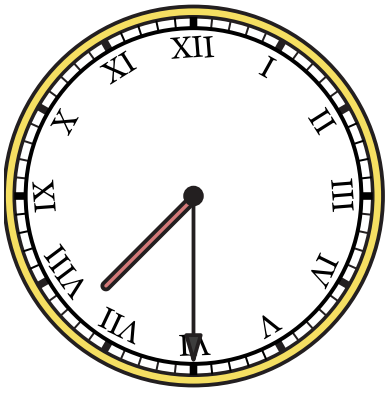

9) 3:10

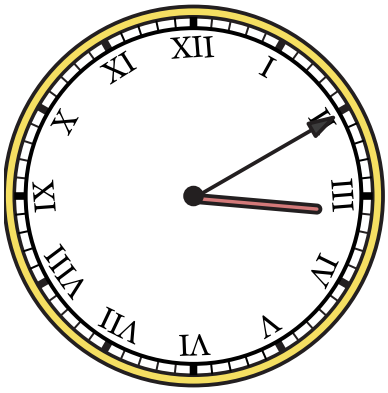